OCR

# Monday 19 May 2014 – Morning

## A2 GCE MATHEMATICS

**4729/01** Mechanics 2

**QUESTION PAPER**

Candidates answer on the Printed Answer Book.

**OCR supplied materials:**
- Printed Answer Book 4729/01
- List of Formulae (MF1)

**Other materials required:**
- Scientific or graphical calculator

**Duration:** 1 hour 30 minutes

*3171576107*

### INSTRUCTIONS TO CANDIDATES

These instructions are the same on the Printed Answer Book and the Question Paper.

- The Question Paper will be found inside the Printed Answer Book.
- Write your name, centre number and candidate number in the spaces provided on the Printed Answer Book. Please write clearly and in capital letters.
- **Write your answer to each question in the space provided in the Printed Answer Book**. Additional paper may be used if necessary but you must clearly show your candidate number, centre number and question number(s).
- Use black ink. HB pencil may be used for graphs and diagrams only.
- Answer **all** the questions.
- Read each question carefully. Make sure you know what you have to do before starting your answer.
- Do **not** write in the bar codes.
- You are permitted to use a scientific or graphical calculator in this paper.
- Give non-exact numerical answers correct to 3 significant figures unless a different degree of accuracy is specified in the question or is clearly appropriate.
- The acceleration due to gravity is denoted by $g$ m s$^{-2}$. Unless otherwise instructed, when a numerical value is needed, use $g = 9.8$.

### INFORMATION FOR CANDIDATES

This information is the same on the Printed Answer Book and the Question Paper.

- The number of marks is given in brackets **[ ]** at the end of each question or part question on the Question Paper.
- **You are reminded of the need for clear presentation in your answers.**
- The total number of marks for this paper is **72**.
- The Printed Answer Book consists of **16** pages. The Question Paper consists of **4** pages. Any blank pages are indicated.

### INSTRUCTION TO EXAMS OFFICER / INVIGILATOR

- Do not send this Question Paper for marking; it should be retained in the centre or recycled. Please contact OCR Copyright should you wish to re-use this document.

© OCR 2014 [M/102/2702]
DC (LK/SW) 79626/3
OCR is an exempt Charity

**1** A football is kicked from horizontal ground with speed $20\,\text{m}\,\text{s}^{-1}$ at an angle of $\theta°$ above the horizontal. The greatest height the football reaches above ground level is 2.44 m. By modelling the football as a particle and ignoring air resistance, find

**(i)** the value of $\theta$, **[2]**

**(ii)** the range of the football. **[2]**

**2** A uniform solid cylinder of height 12 cm and radius $r$ cm is in equilibrium on a rough inclined plane with one of its circular faces in contact with the plane.

**(i)** The cylinder is on the point of toppling when the angle of inclination of the plane to the horizontal is 21°. Find $r$. **[3]**

The cylinder is now placed on a different inclined plane with one of its circular faces in contact with the plane. This plane is also inclined at 21° to the horizontal. The coefficient of friction between this plane and the cylinder is $\mu$.

**(ii)** The cylinder slides down this plane but does not topple. Find an inequality for $\mu$. **[2]**

**3**

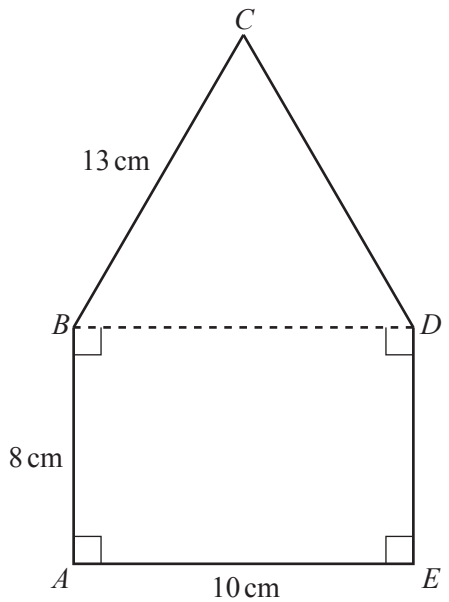


A uniform lamina $ABCDE$ consists of a rectangle $ABDE$ and an isosceles triangle $BCD$ joined along their common edge. $AB = DE = 8\,\text{cm}$, $AE = BD = 10\,\text{cm}$ and $BC = CD = 13\,\text{cm}$ (see diagram).

**(i)** Find the distance of the centre of mass of the lamina from $AE$. **[5]**

**(ii)** The lamina is freely suspended from $B$ and hangs in equilibrium. Calculate the angle that $BD$ makes with the vertical. **[3]**

**4**

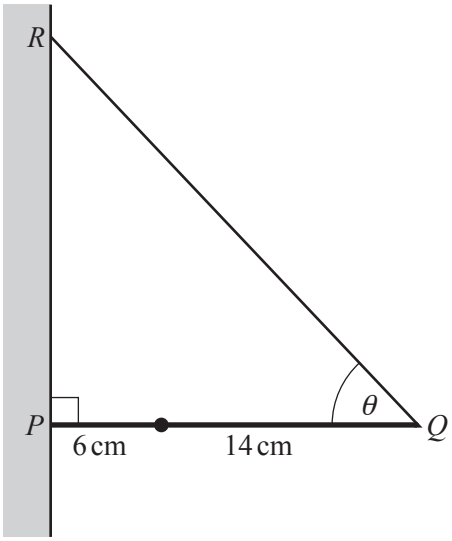


A uniform rod $PQ$ has weight 18 N and length 20 cm. The end $P$ rests against a rough vertical wall. A particle of weight 3 N is attached to the rod at a point 6 cm from $P$. The rod is held in a horizontal position, perpendicular to the wall, by a light inextensible string attached to the rod at $Q$ and to a point $R$ on the wall vertically above $P$, as shown in the diagram. The string is inclined at an angle $\theta$ to the horizontal, where $\sin\theta = \frac{3}{5}$. The system is in limiting equilibrium.

**(i)** Find the tension in the string. **[3]**

**(ii)** Find the magnitude of the force exerted by the wall on the rod. **[4]**

**(iii)** Find the coefficient of friction between the wall and the rod. **[2]**

**5** **(i)** A car of mass 800 kg is moving at a constant speed of $20\,\mathrm{m\,s^{-1}}$ on a straight road down a hill inclined at an angle $\alpha$ to the horizontal. The engine of the car works at a constant rate of 10 kW and there is a resistance to motion of 1300 N. Show that $\sin\alpha = \frac{5}{49}$. **[4]**

**(ii)** The car now travels up the same hill and its engine now works at a constant rate of 20 kW. The resistance to motion remains 1300 N. The car starts from rest and its speed is $8\,\mathrm{m\,s^{-1}}$ after it has travelled a distance of 22.1 m. Calculate the time taken by the car to travel this distance. **[5]**

**6** Two small spheres $A$ and $B$, of masses $2m$ kg and $3m$ kg respectively, are moving in opposite directions along the same straight line towards each other on a smooth horizontal surface. $A$ has speed $4\,\mathrm{m\,s^{-1}}$ and $B$ has speed $2\,\mathrm{m\,s^{-1}}$ before they collide. The coefficient of restitution between $A$ and $B$ is 0.4.

**(i)** Find the speed of each sphere after the collision. **[6]**

**(ii)** Find, in terms of $m$, the loss of kinetic energy during the collision. **[4]**

**(iii)** Given that the magnitude of the impulse exerted on $A$ by $B$ during the collision is 2.52 N s, find $m$. **[3]**

**7**

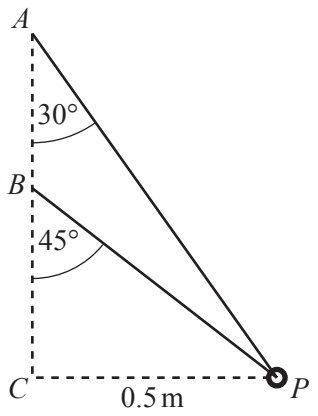


A small smooth ring $P$ of mass 0.4 kg is threaded onto a light inextensible string fixed at $A$ and $B$ as shown in the diagram, with $A$ vertically above $B$. The string is inclined to the vertical at angles of 30° and 45° at $A$ and $B$ respectively. $P$ moves in a horizontal circle of radius 0.5 m about a point $C$ vertically below $B$.

**(i)** Calculate the tension in the string. **[3]**

**(ii)** Calculate the speed of $P$. **[3]**

The end of the string at $B$ is moved so both ends of the string are now fixed at $A$.

**(iii)** Show that, when the string is taut, $AP$ is now 0.854 m correct to 3 significant figures. **[2]**

$P$ moves in a horizontal circle with angular speed $3.46\,\text{rad}\,\text{s}^{-1}$.

**(iv)** Find the tension in the string and the angle that the string now makes with the vertical. **[4]**

**8** A child is trying to throw a small stone to hit a target painted on a vertical wall. The child and the wall are on horizontal ground. The child is standing a horizontal distance of 8 m from the base of the wall. The child throws the stone from a height of 1 m with speed $12\,\text{m}\,\text{s}^{-1}$ at an angle of 20° above the horizontal.

**(i)** Find the direction of motion of the stone when it hits the wall. **[6]**

The child now throws the stone with a speed of $V\,\text{m}\,\text{s}^{-1}$ from the same initial position and still at an angle of 20° above the horizontal. This time the stone hits the target which is 2.5 m above the ground.

**(ii)** Find $V$. **[6]**

**Copyright Information**

OCR is committed to seeking permission to reproduce all third-party content that it uses in its assessment materials. OCR has attempted to identify and contact all copyright holders whose work is used in this paper. To avoid the issue of disclosure of answer-related information to candidates, all copyright acknowledgements are reproduced in the OCR Copyright Acknowledgements Booklet. This is produced for each series of examinations and is freely available to download from our public website (www.ocr.org.uk) after the live examination series.

If OCR has unwittingly failed to correctly acknowledge or clear any third-party content in this assessment material, OCR will be happy to correct its mistake at the earliest possible opportunity.

For queries or further information please contact the Copyright Team, First Floor, 9 Hills Road, Cambridge CB2 1GE.

OCR is part of the Cambridge Assessment Group; Cambridge Assessment is the brand name of University of Cambridge Local Examinations Syndicate (UCLES), which is itself a department of the University of Cambridge.

© OCR 2014